Determine what the value of A means in each problem.

1)

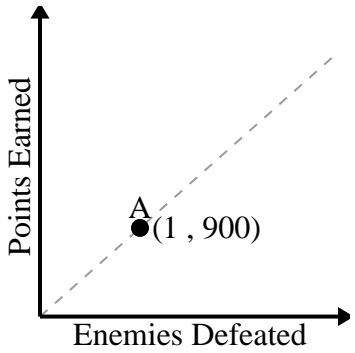

2)

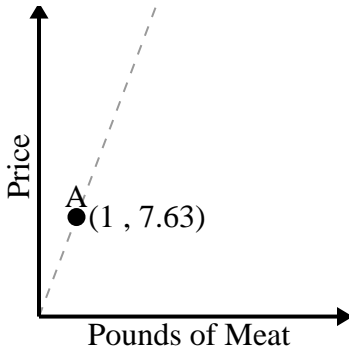

3)

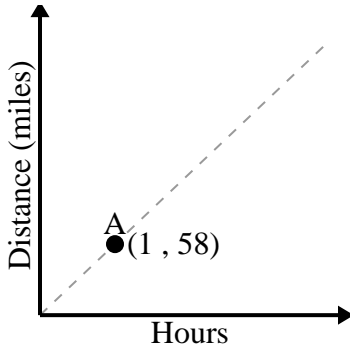

4)

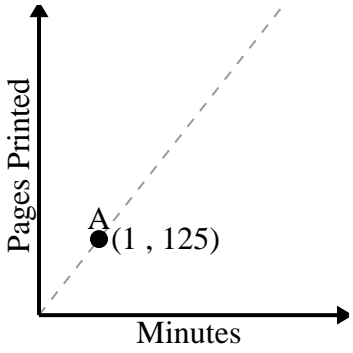

5)

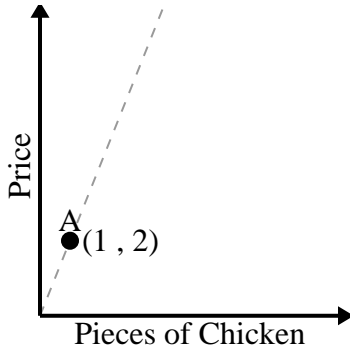

6)

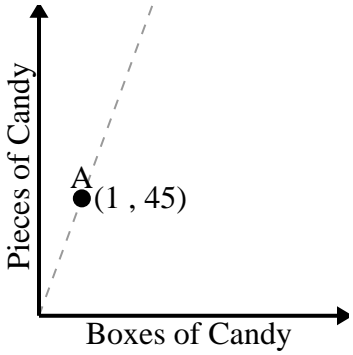

1-6	83	67	50	33	17	0

Determine what the value of A means in each problem.

1)

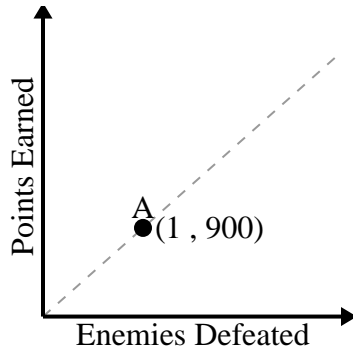

For every enemy defeated 900 points are earned.

2)

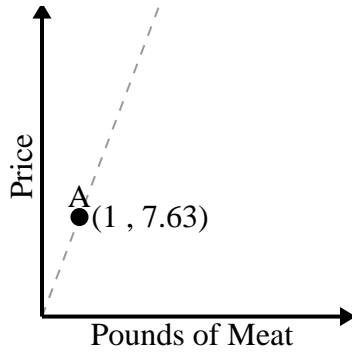

Every pound of meat costs $7.63.

3)

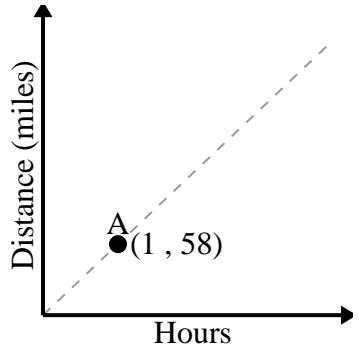

Every hour 58 miles are travelled.

4)

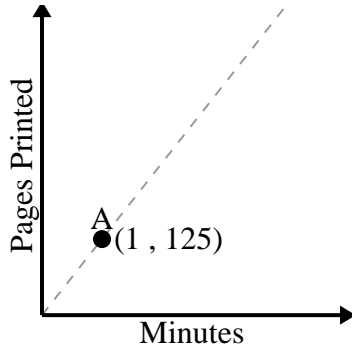

Every minute 125 pages are printed.

5)

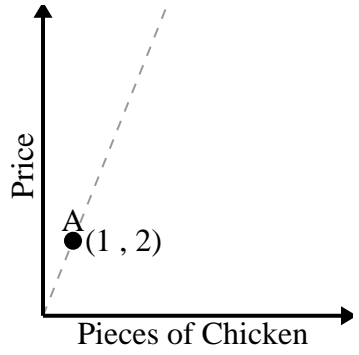

Every piece of chicken costs $2.

6)

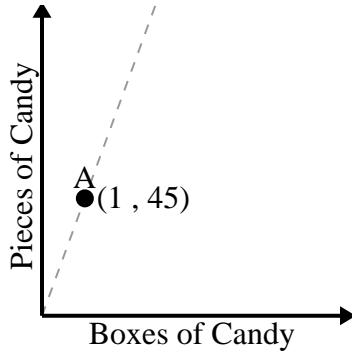

Every box of candy has 45 pieces of candy.

1-6	83	67	50	33	17	0